Name: _____ Teacher: _____

Grade & Section: _____ Date: _____

5 Multiplication

Find the product of the numbers below. Write your answer in the space below each problem.

5 x 1

5 x 1 = ____

5 x 2

5 x 2 = ____

5 x 3

5 x 3 = ____

5 x 4

5 x 4 = ____

5 x 5

5 x 5 = ____

5 x 6

5 x 6 = ____